SUNSHINE MATH-1
Venus, XXV

*Name:*_____

(This shows my own thinking.)

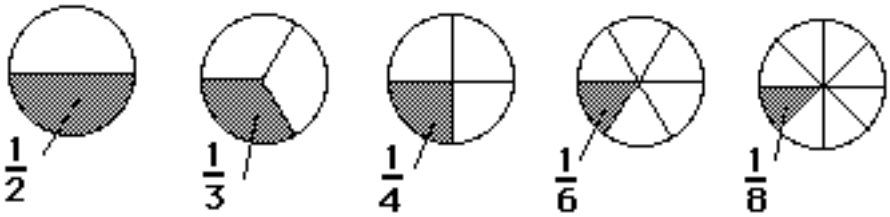

★ 1. Which piece of pie is the biggest? Write the fraction.

Answer: _____

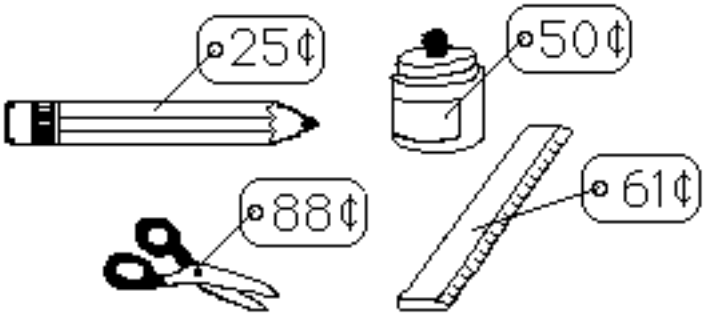

★★★ 2. Use the tax chart to find the total cost for each item.

Tax Chart

Cost of an item	Tax
From 1¢ to 20¢	1¢
From 21¢ to 40¢	2¢
From 41¢ to 60¢	3¢
From 61¢ to 80¢	4¢
From 81¢ to $1	5¢

Answer: A pencil costs ____. Paste costs ____.

Scissors cost ____. A ruler costs ____.

★★ 3. Mary had $5.00. She bought bread for $1.00 and a candy bar for $1.00. How much change should she get from the store clerk?

Answer: _____

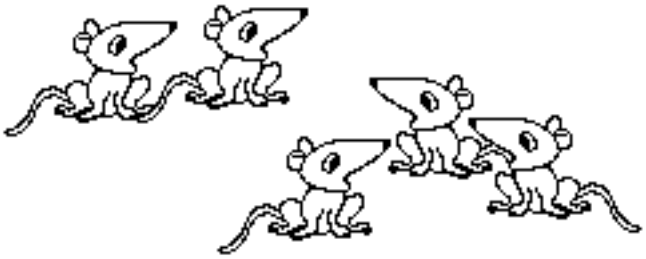

★★★★ 4. How many ways are there for 5 mice to live in two houses? Hint! Finish the chart.

0	5
1	4

Answer: There are ____ ways.

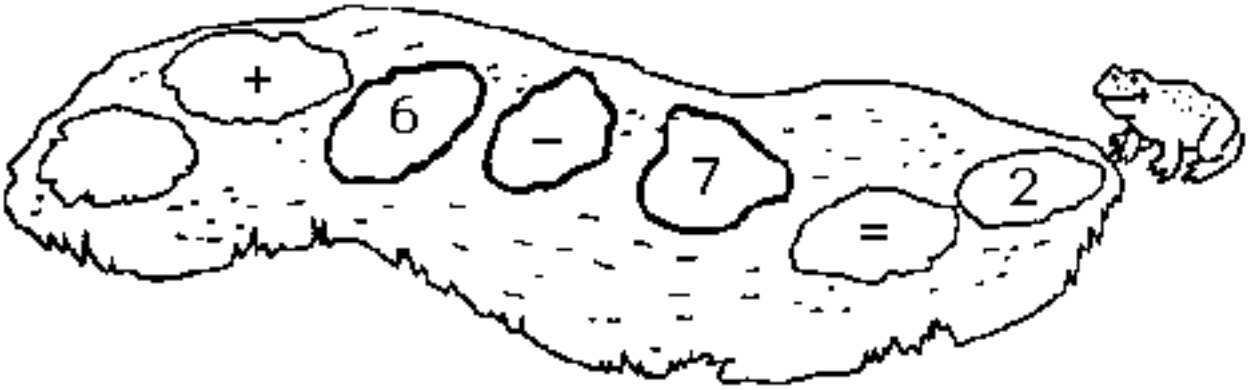

★★ 5. Help Fred Frog hop back across the pond. Fill in the missing number on the lily pad.

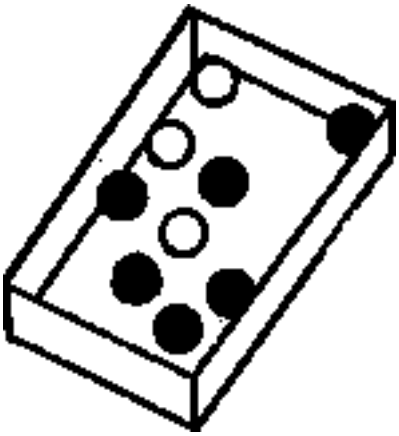

★★ 6. Wayne had to pick up a marble without looking. Which one did he probably get, black or white?

Answer: He probably got a _____ marble.